Copyright © 2019 THE SUPER MOMS CLUB https://thesupermomsclub.com

NUMBER BONDS OF 4

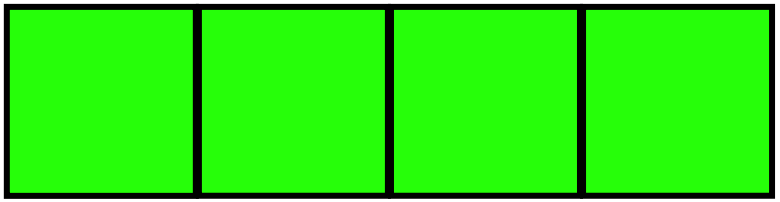

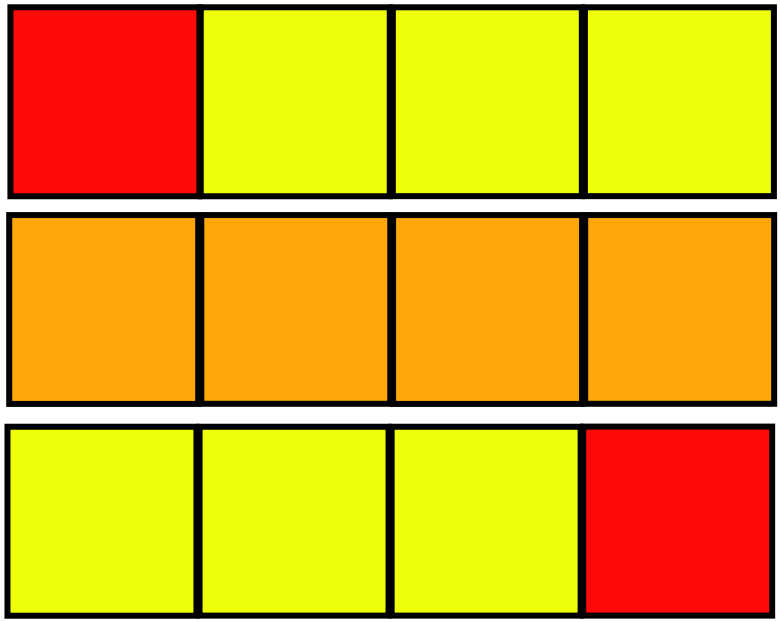

1 + 3 = 4

2 + 2 = 4

3 + 1 = 4

Copyright © 2019 THE SUPER MOMS CLUB https://thesupermomsclub.com

LET'S PRACTICE NUMBER BONDS OF 4

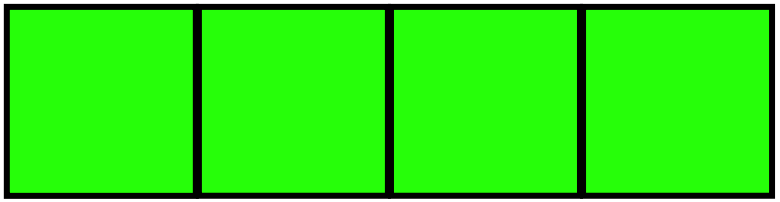

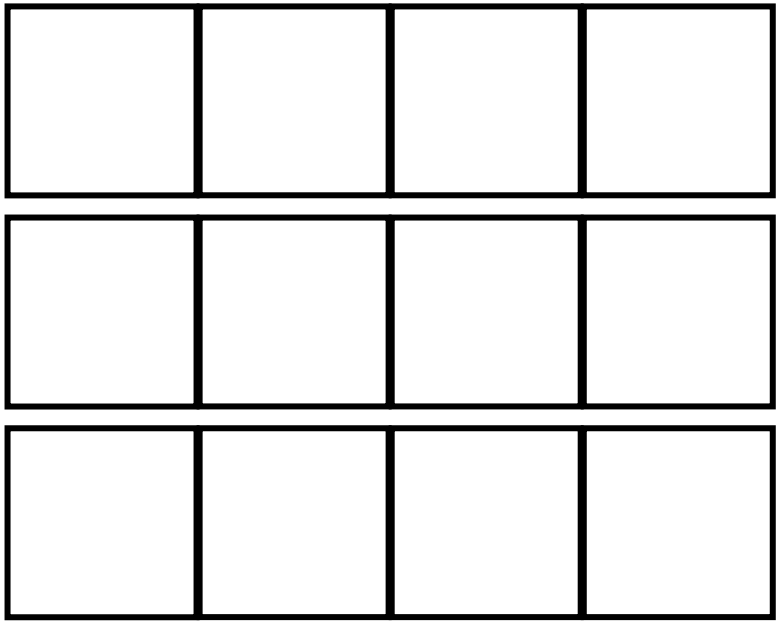

1 + __ = 4

__ + 2 = 4

3 + __ = 4