Copyright © 2019 THE SUPER MOMS CLUB https://thesupermomsclub.com

NUMBER BONDS OF 8

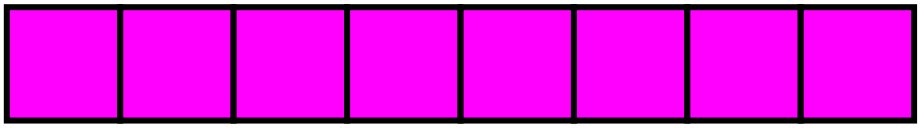

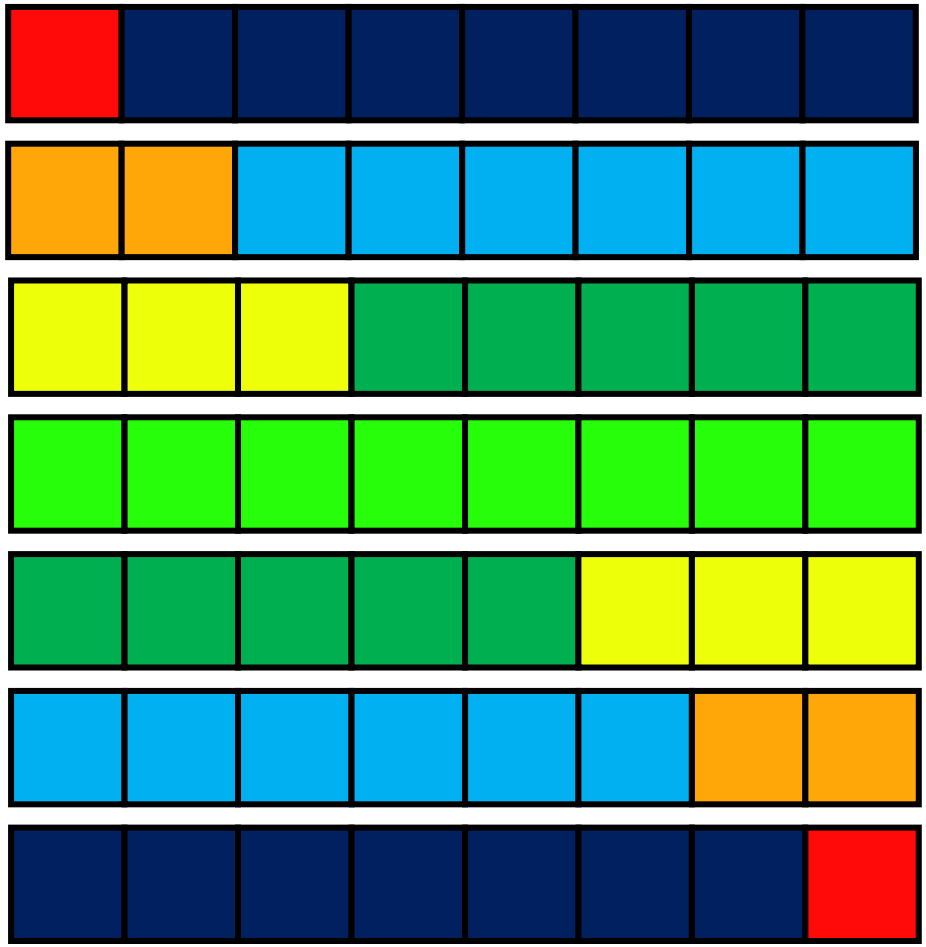

1 + 7 = 8

2 + 6 = 8

3 + 5 = 8

4 + 4 = 8

5 + 3 = 8

6 + 2 = 8

7 + 1 = 8

Copyright © 2019 THE SUPER MOMS CLUB https://thesupermomsclub.com

LET'S PRACTICE NUMBER BONDS OF 8

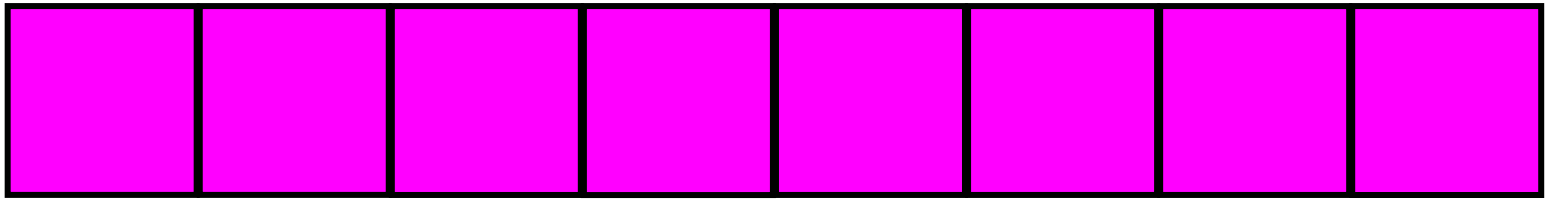

USE YOUR NUMBER BONDS BLOCKS ABOVE TO HELP WITH THE SUMS BELOW

1 + __ = 8	2 + __ = 8
2 + __ = 8	7 + __ = 8
3 + __ = 8	4 + __ = 8
4 + __ = 8	6 + __ = 8
5 + __ = 8	3 + __ = 8
6 + __ = 8	1 + __ = 8
7 + __ = 8	5 + __ = 8